Géométrie : les solides.

1.

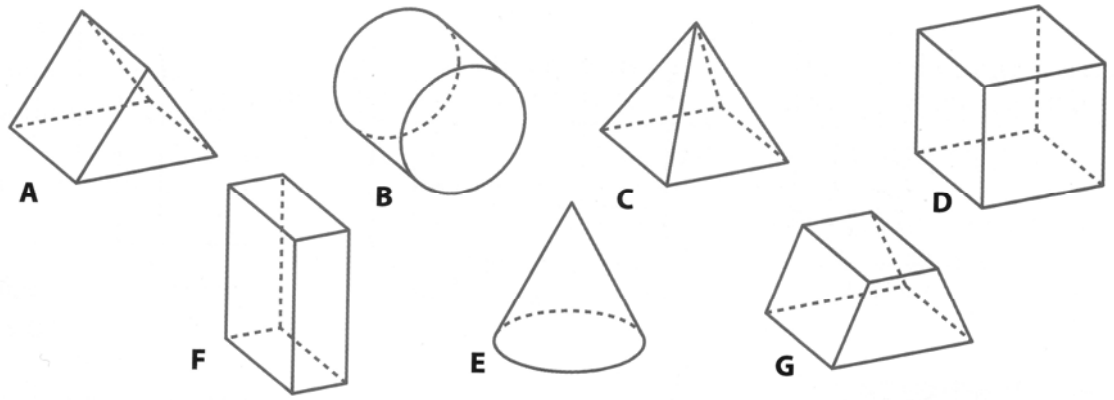

Observe bien les figures géométriques suivantes. Quelles questions pourraient poser un professeur ? Avec votre voisin, écrivez 5 questions sur un transparent.

2.

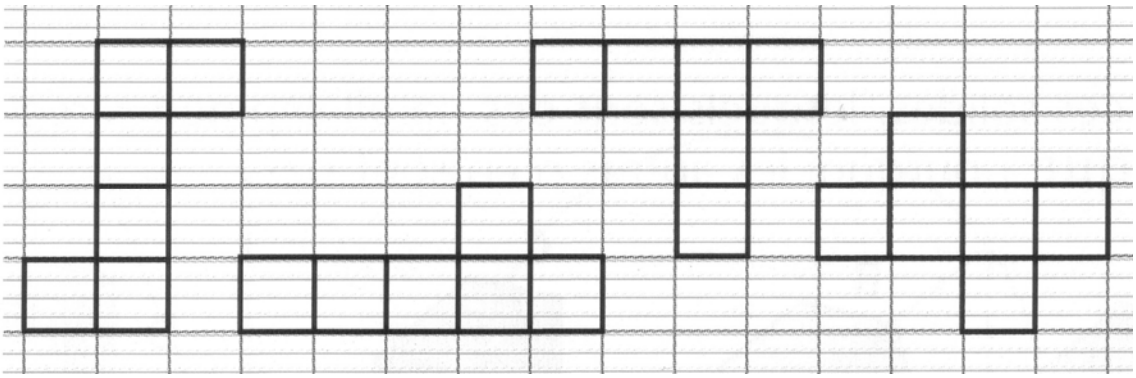

Peut-on construire un cube avec chacun de ces patrons ? Explique.

3. Trace le patron d'une pyramide régulière de côté 5 cm.

4.

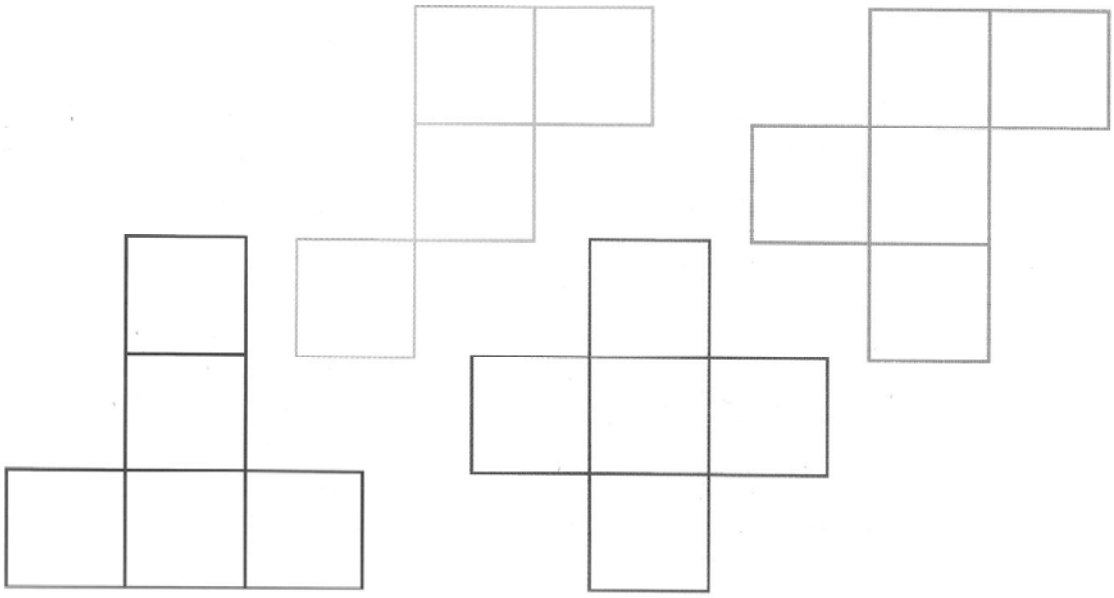

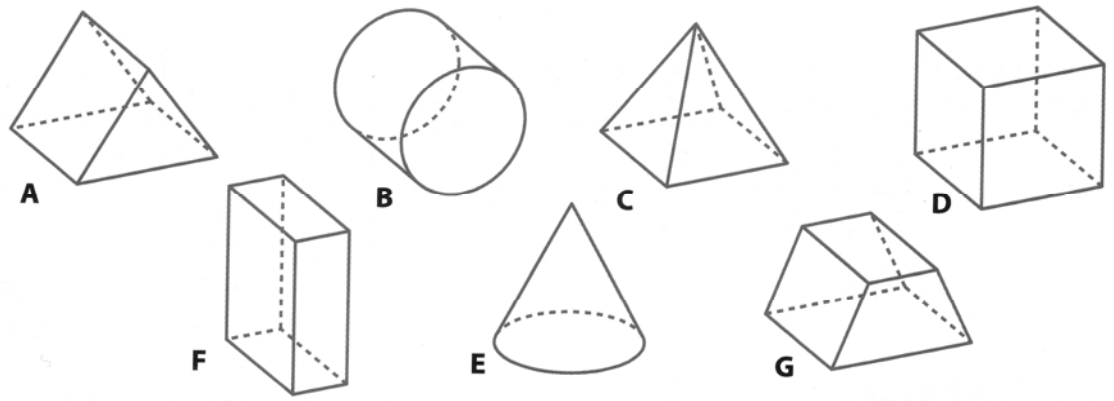

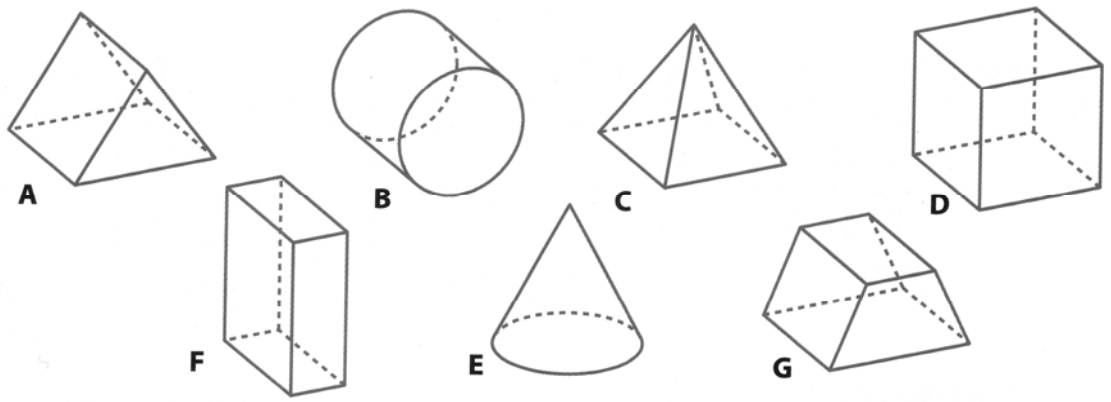

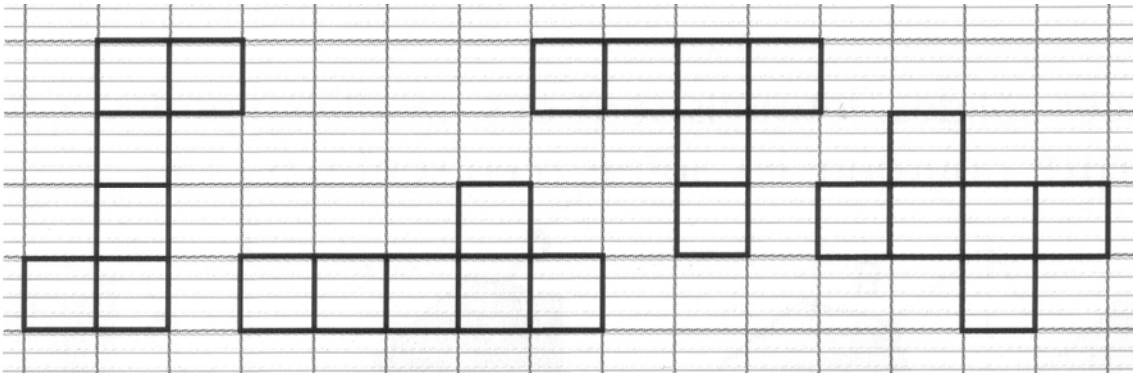

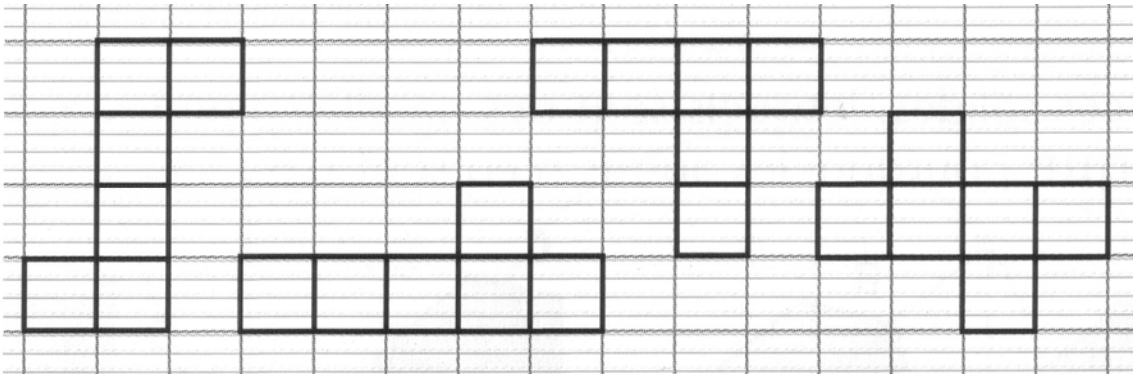

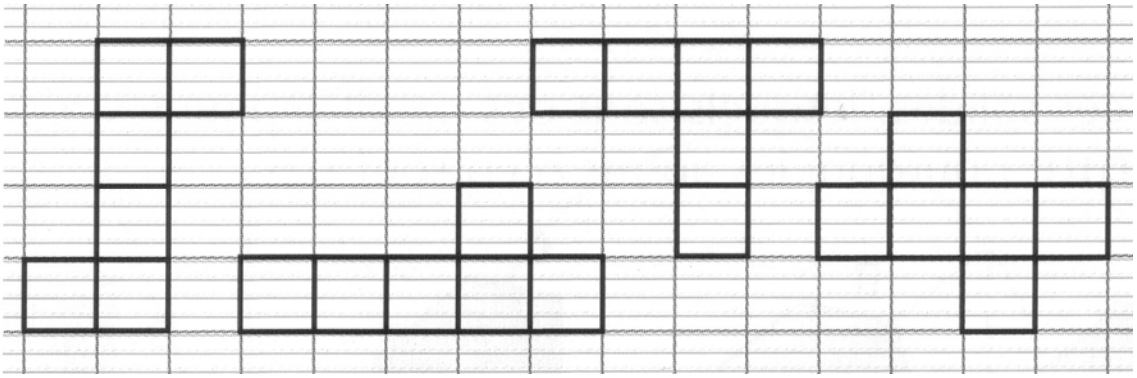

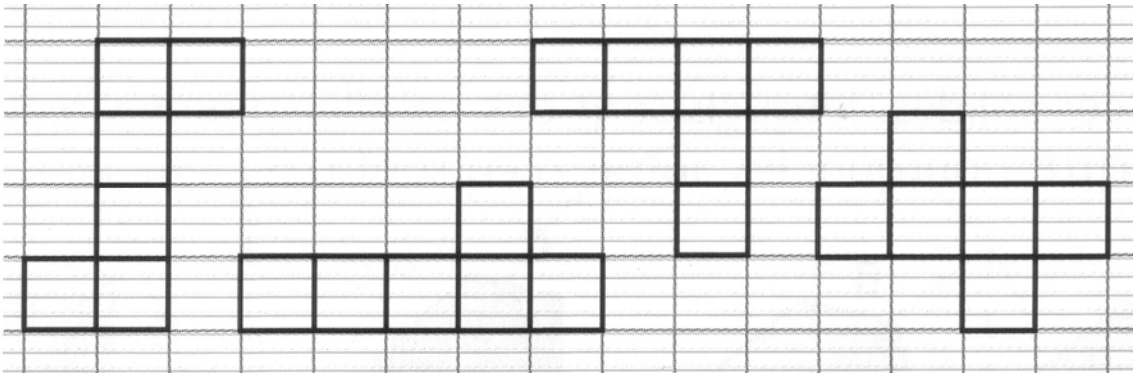

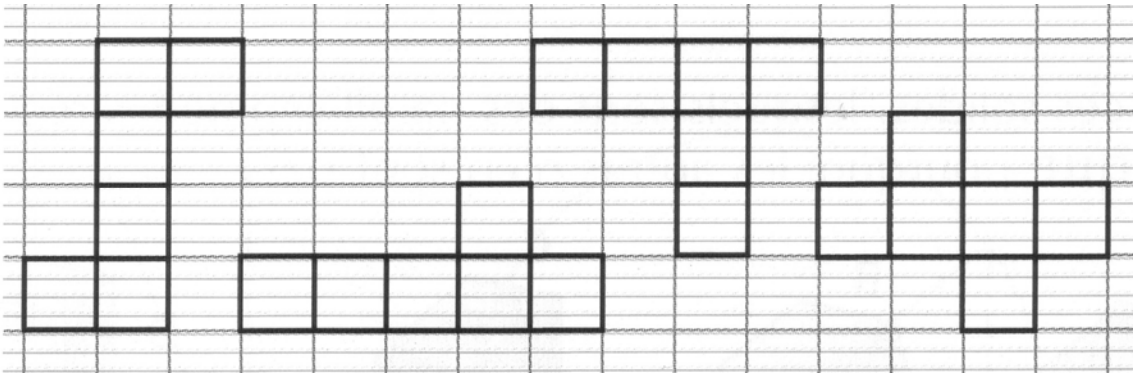

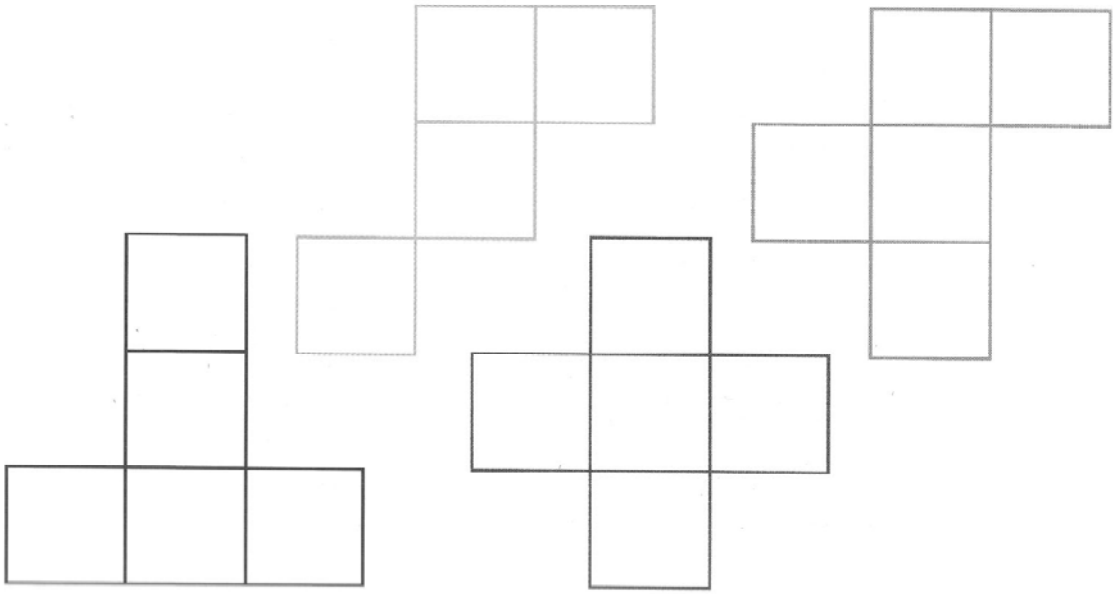

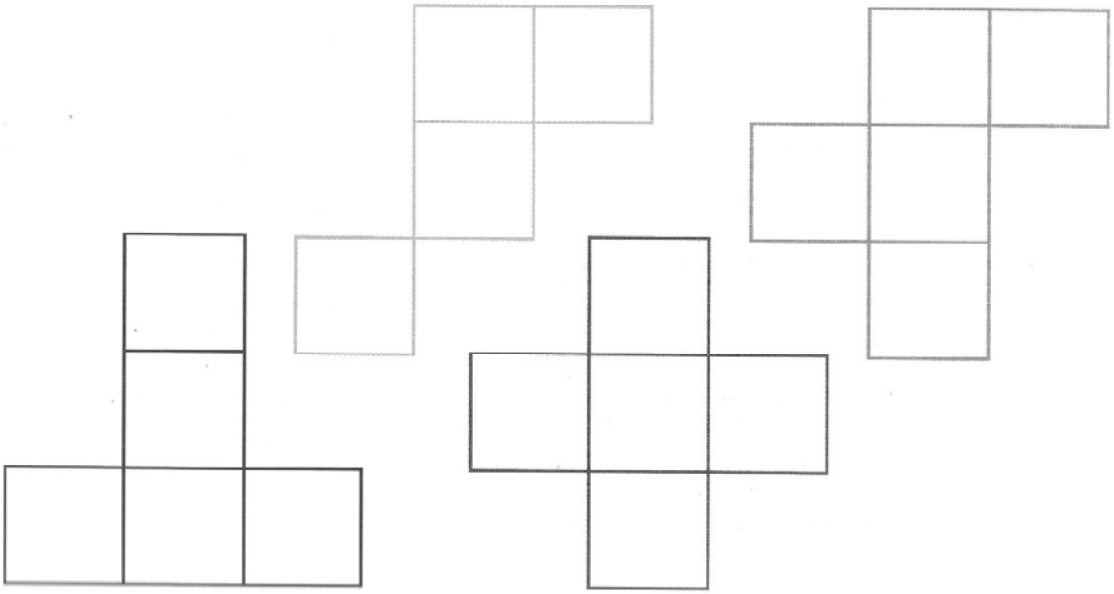

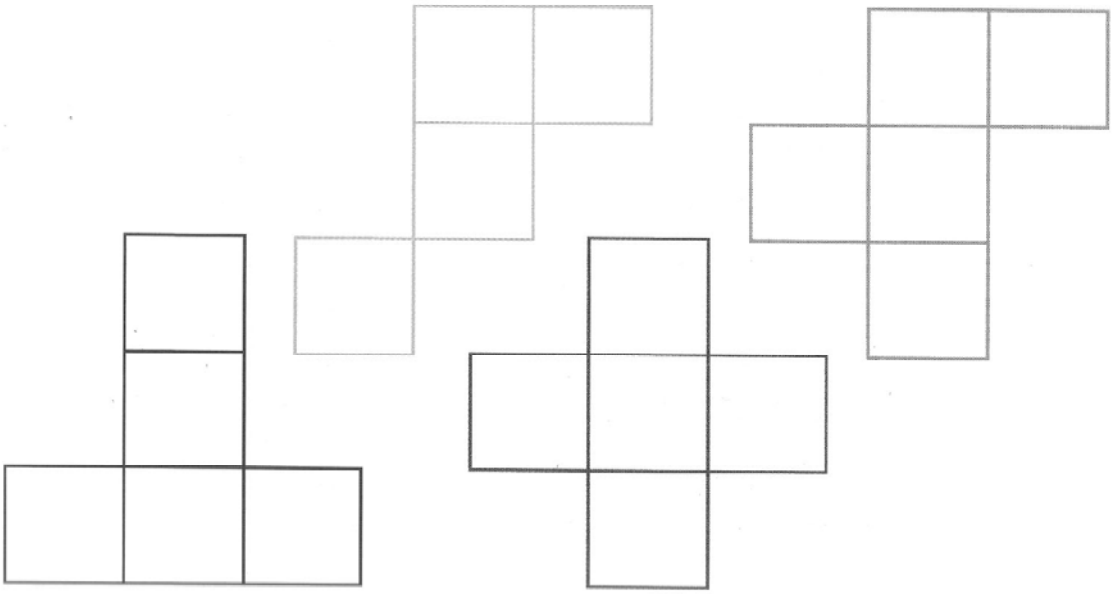

Complète les patrons de ces cubes.

A
B
C
D
F
E
G

A
B
C
D
F
E
G